SUMANDO HASTA 10

Cuenta las imágenes. Súmalas y escribe la suma correcta en el recuadro.

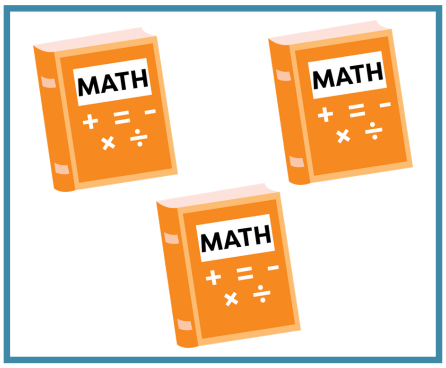

+

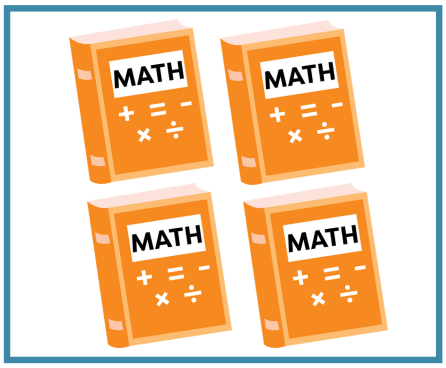

= ☐

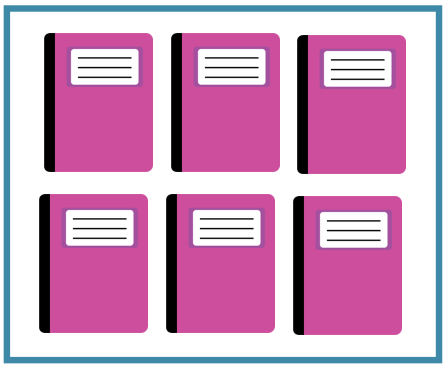

+

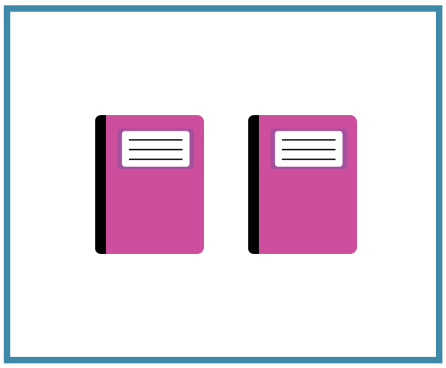

= ☐

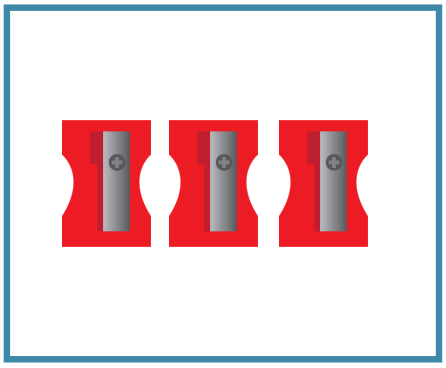

+

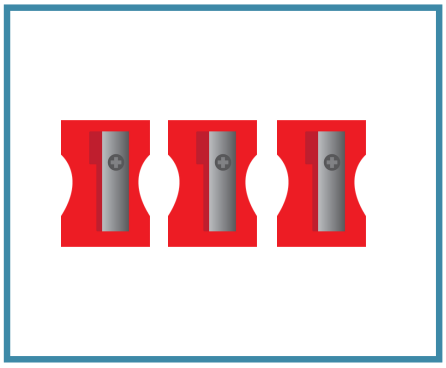

= ☐

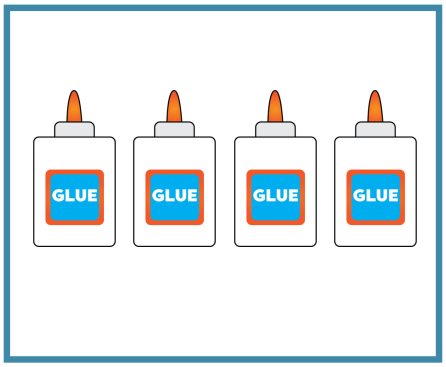

+

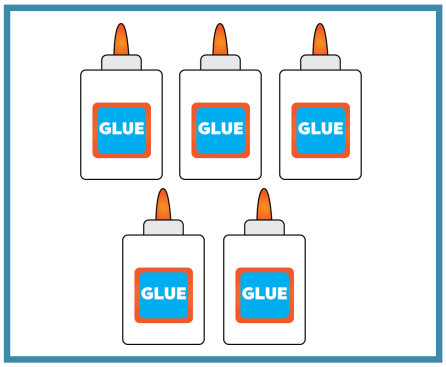

= ☐

SUMANDO HASTA 10

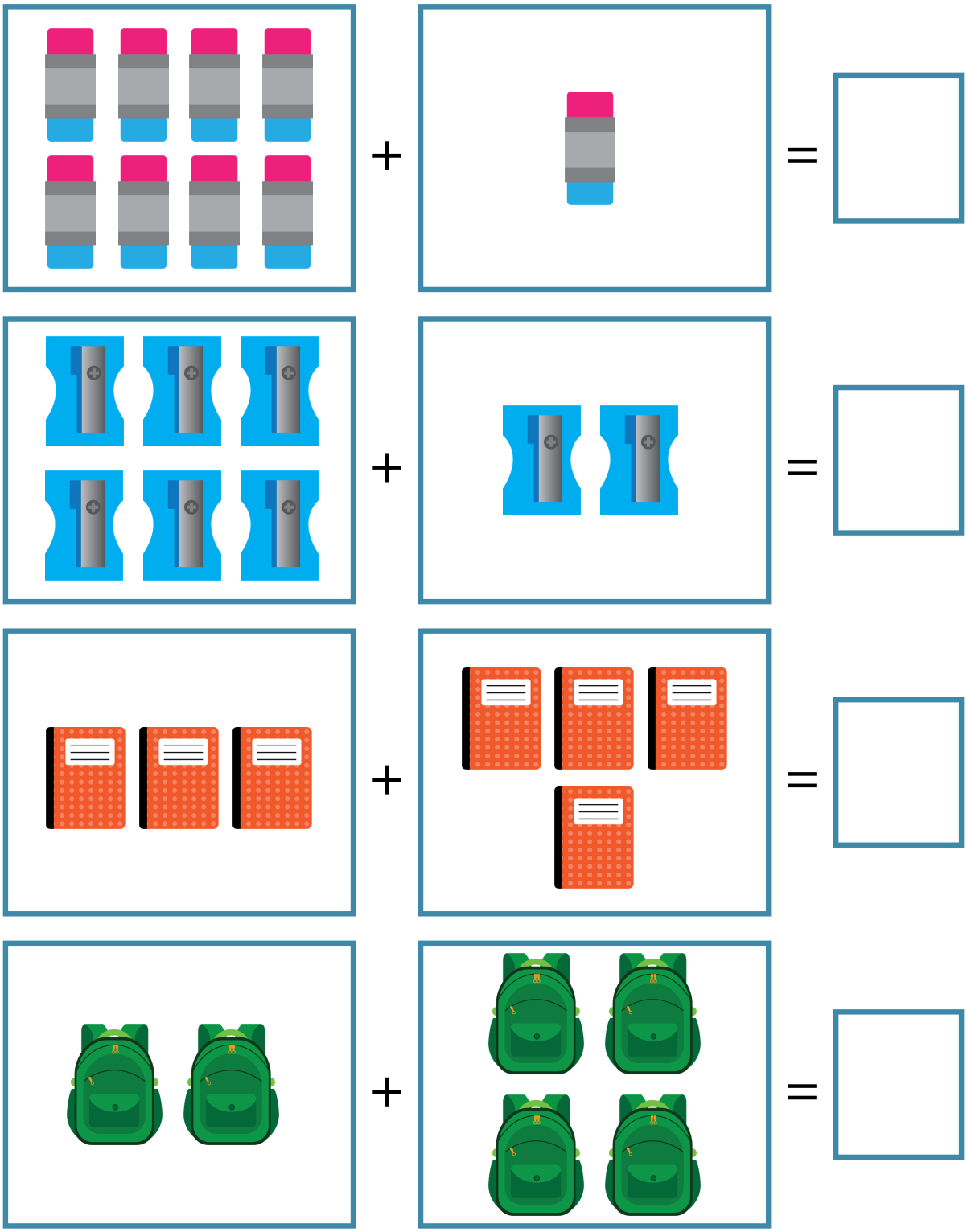

Cuenta las imágenes. Súmalas y escribe la suma correcta en el recuadro.

SUMANDO HASTA 10

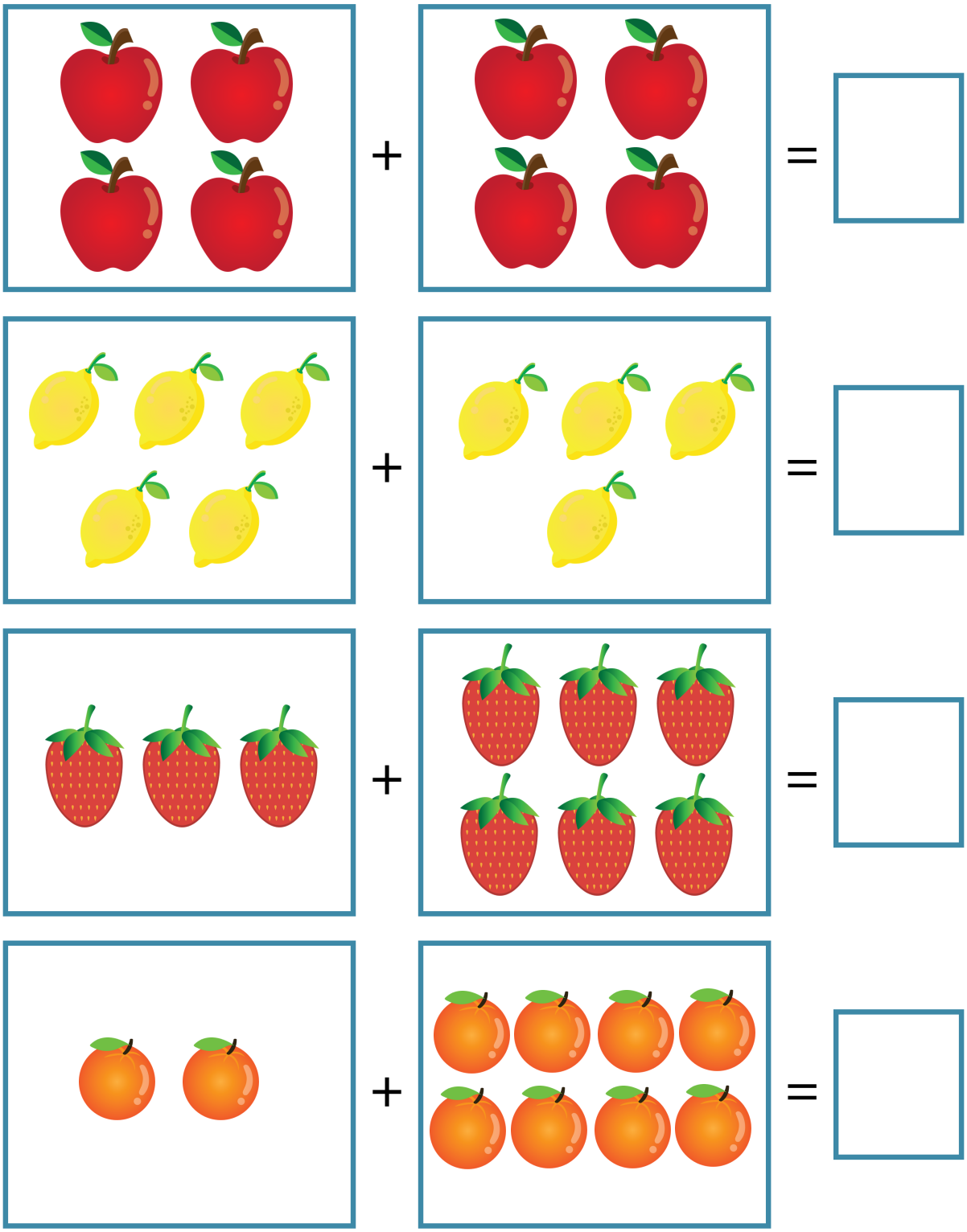

Cuenta las imágenes. Súmalas y escribe la suma correcta en el recuadro.

SUMANDO HASTA 10

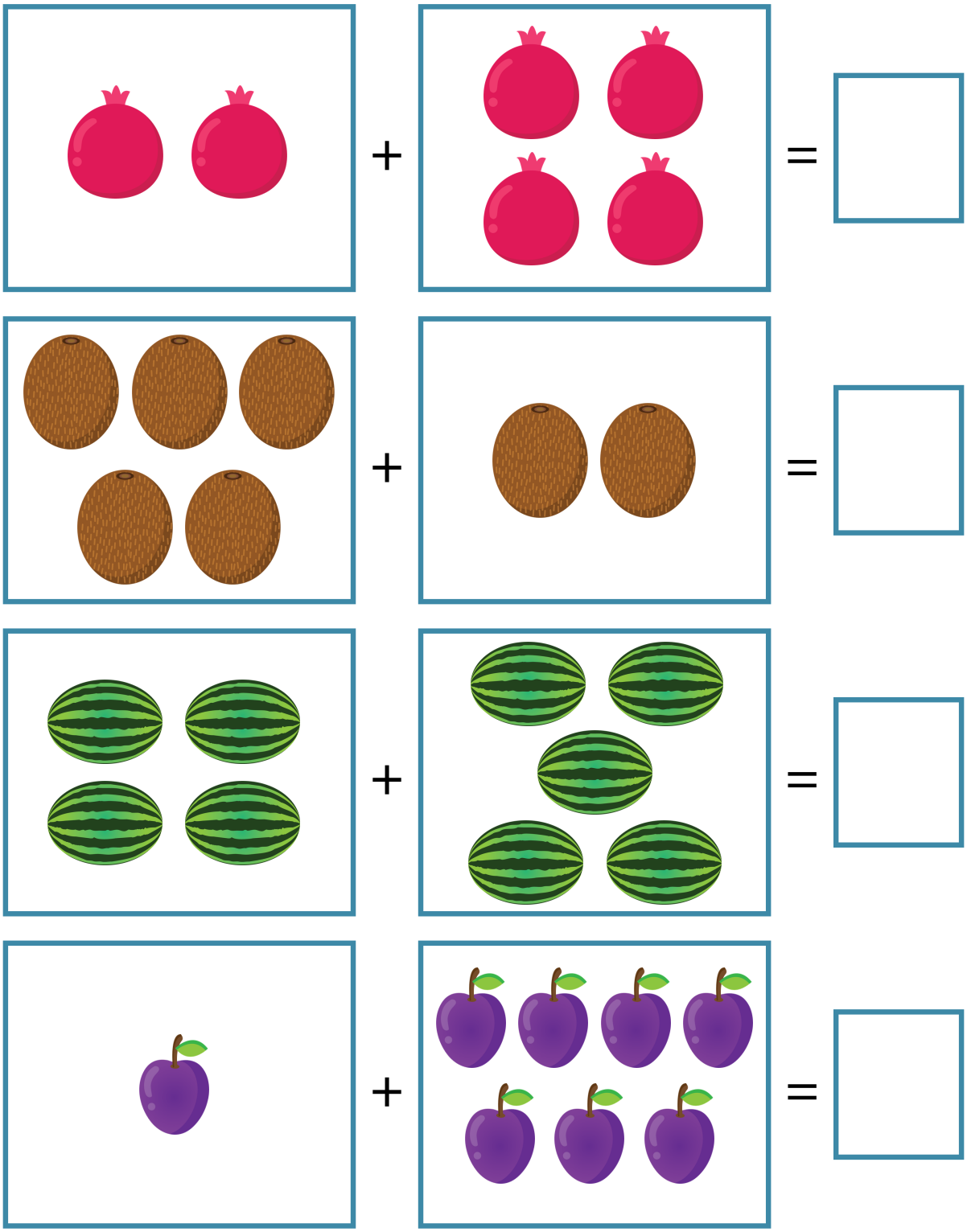

Cuenta las imágenes. Súmalas y escribe la suma correcta en el recuadro.

SUMANDO HASTA 10

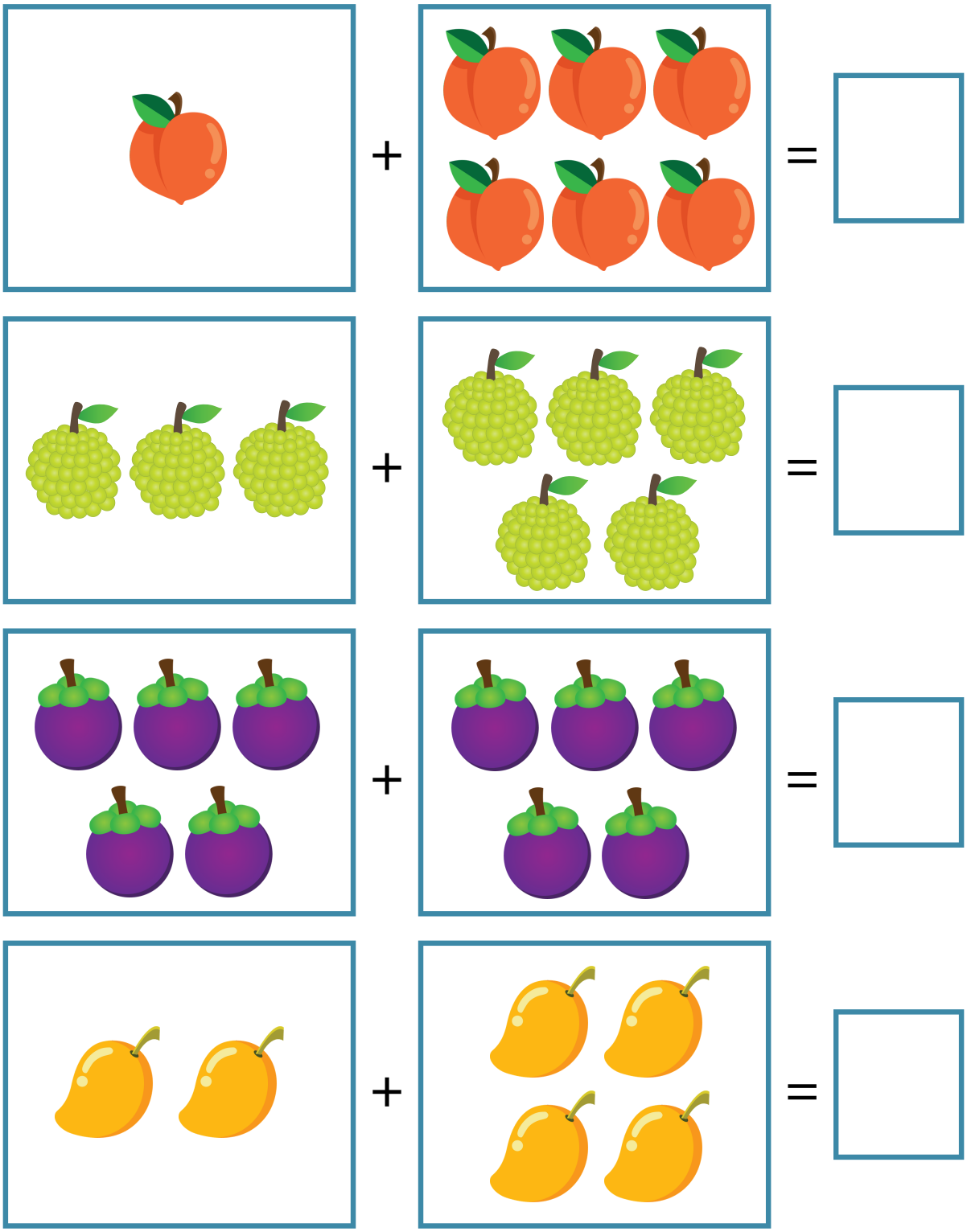

Cuenta las imágenes. Súmalas y escribe la suma correcta en el recuadro.